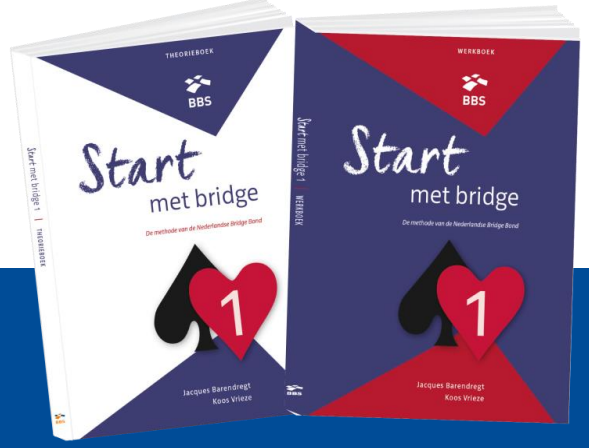


Nederlandse Bridge Bond
Start met bridge

# Start
## met bridge

*Jacques Barendregt en Koos Vrieze*

Hoofdstuk 5

- Tegenspelen
  - uitkomen in een SA-contract
  - uitkomen in een troef-contract

Vormgeving: Jacqueline de Vos Burchart

# Lesdoelen

Herhaling les 4

Uitkomen in een SA-contract

Uitkomen in een troef contract

# Uitkomst en voorspelen

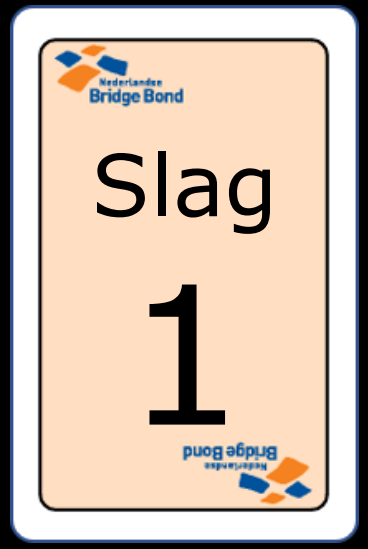


Uitkomst

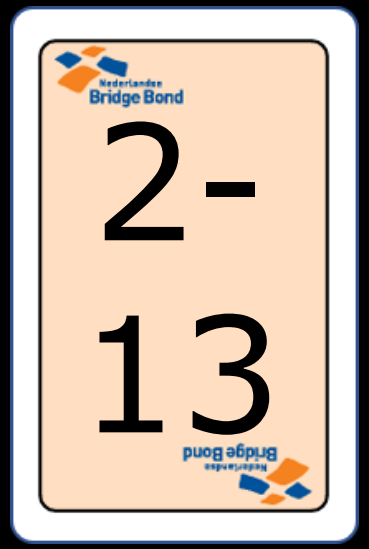


Voorspelen

# Hoe uitkomen?

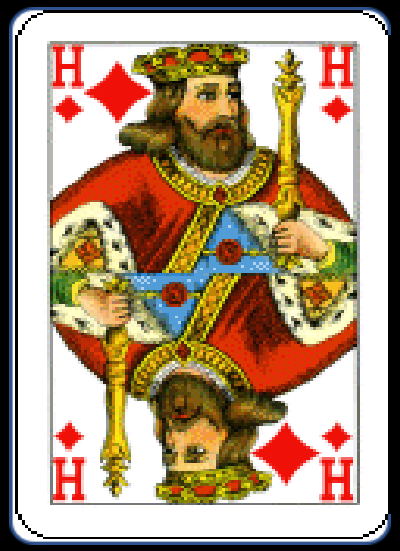

Gedekt

# Uitkomst in SA-contract

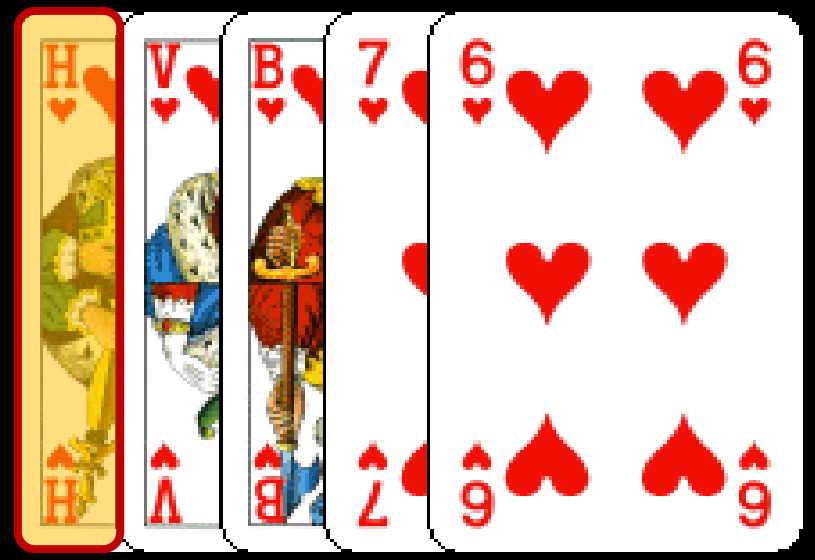

Doel: lengteslagen

Langste kleur

Hoogste v. serie

# Gebroken serie

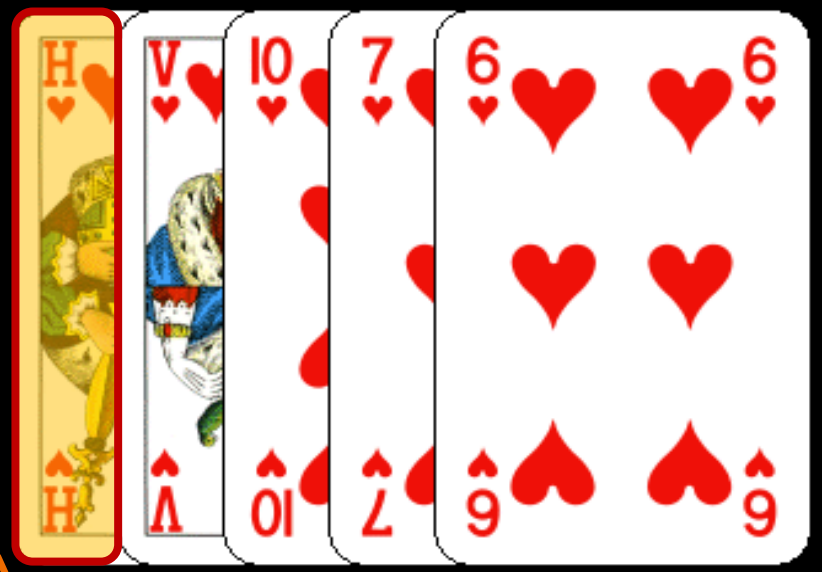

1e

2e

4e

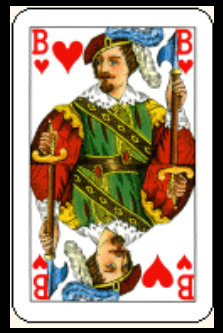

3e ontbreekt

# SA: welke uitkomst?

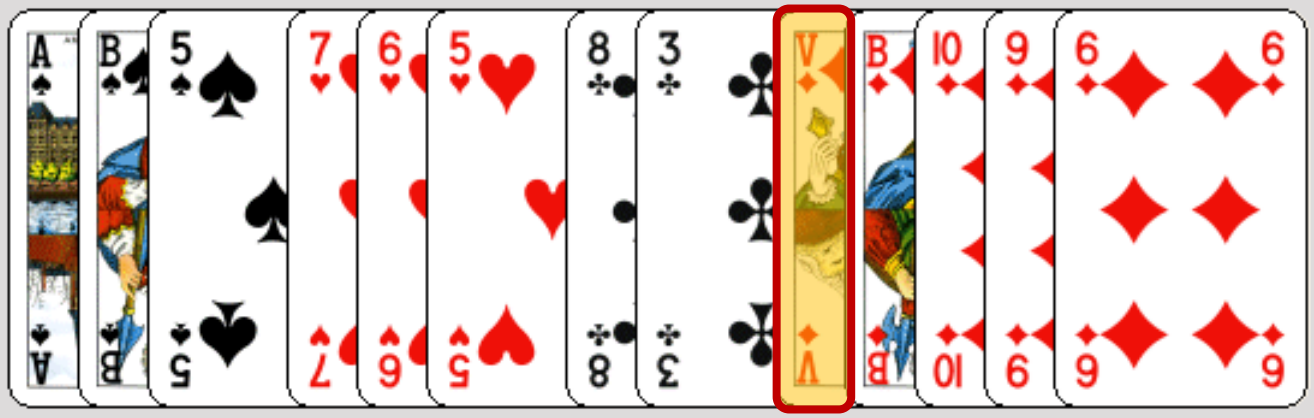

Leider

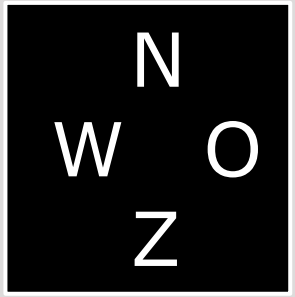


Dummy

Langste kleur?

Serie

♦ doorspelen

# SA: welke uitkomst? (2)

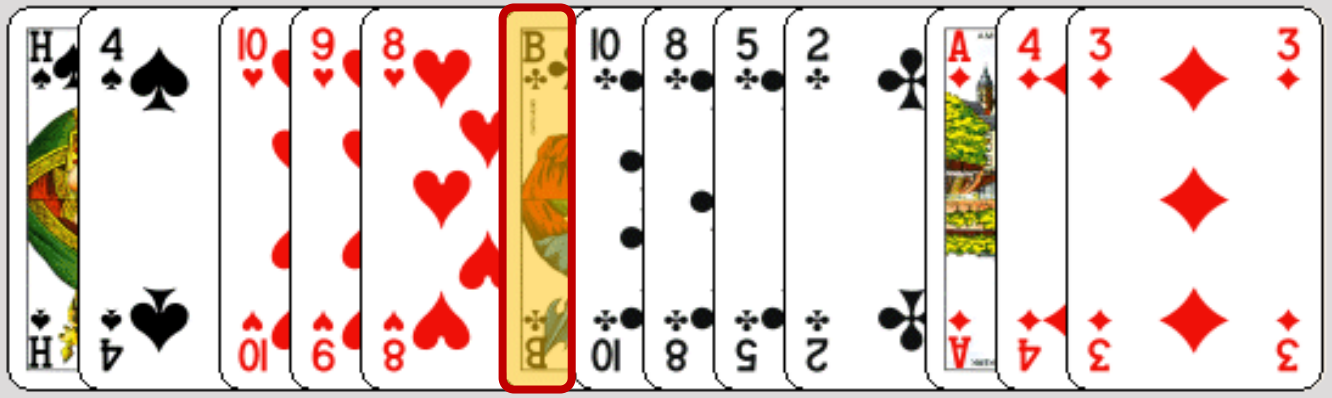

Leider

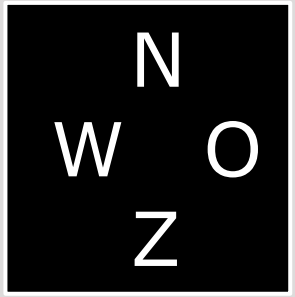


Dummy

Langste kleur?

Gebroken serie

# Zoek de missende honneurs

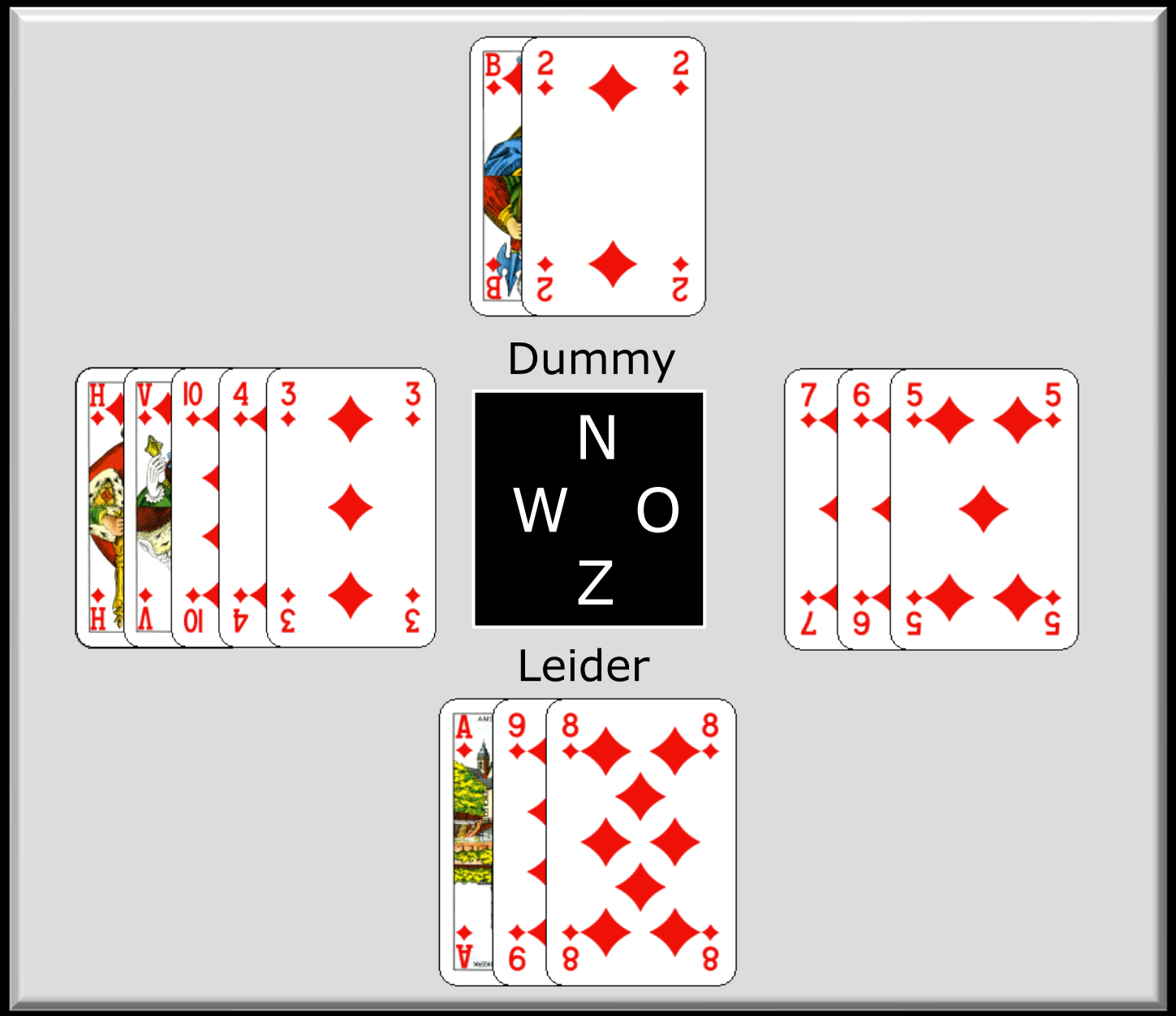


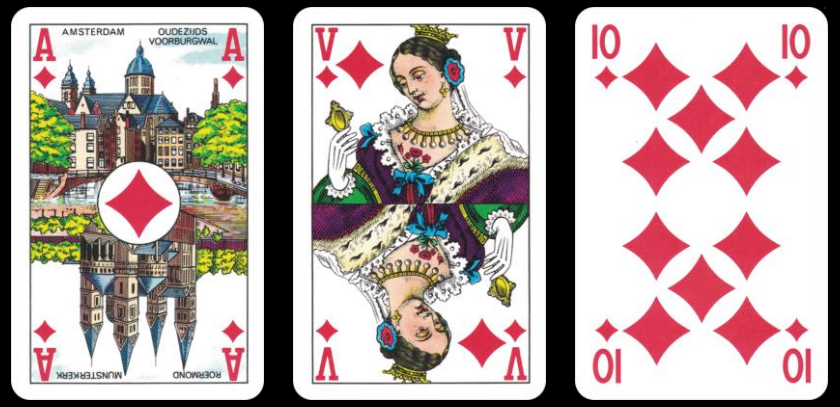

Gebroken serie

# Zoek de missende honneurs (2)

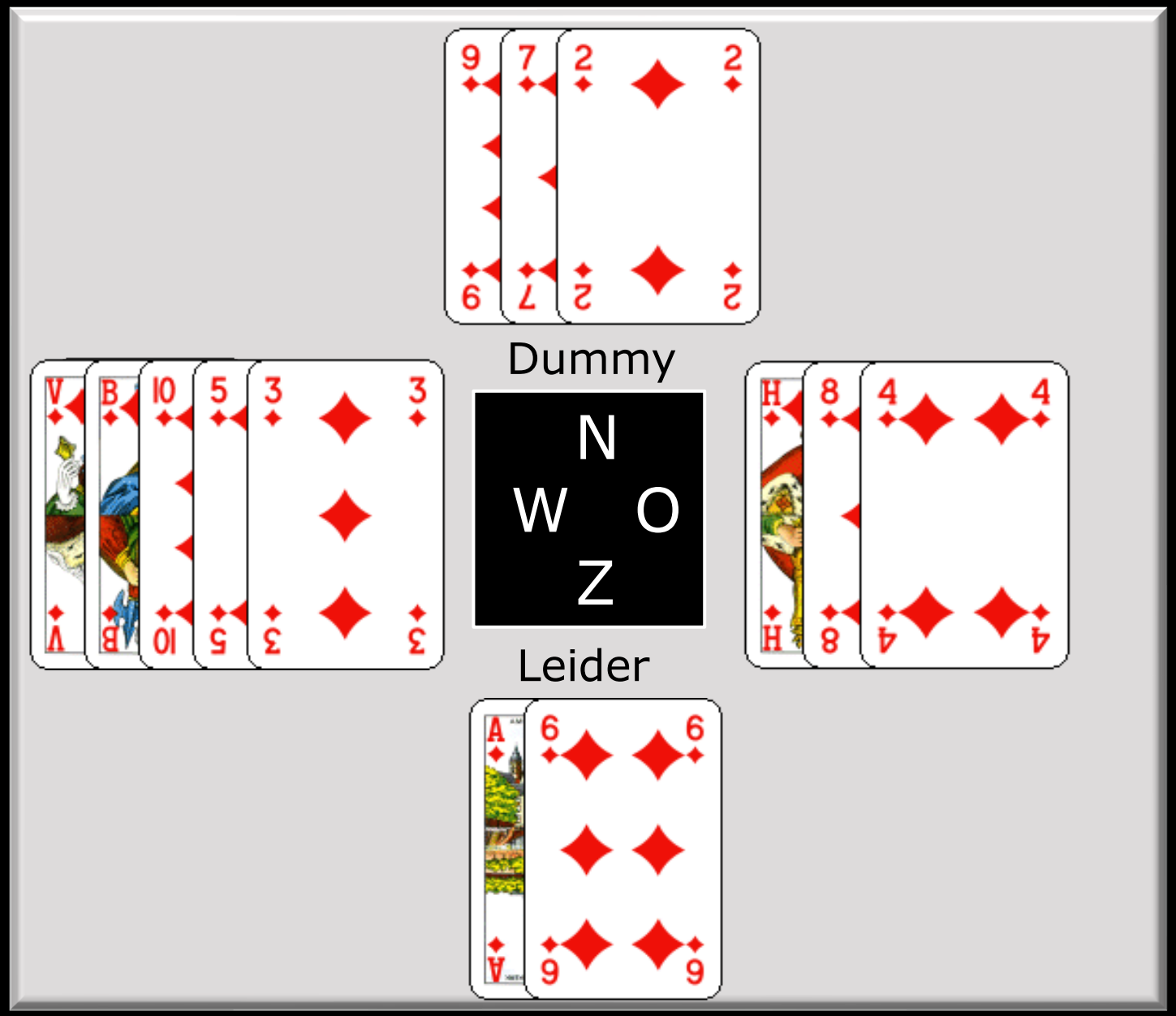


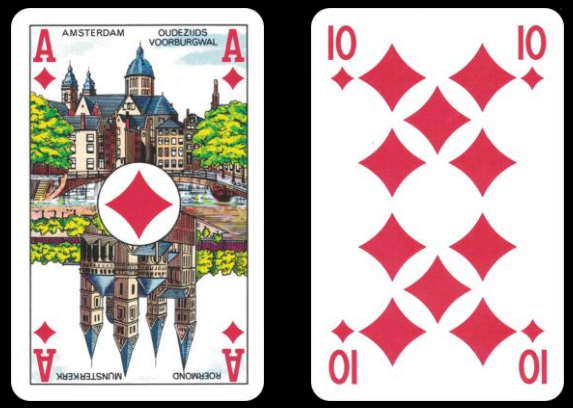

Serie

# SA: welke uitkomst? (3)

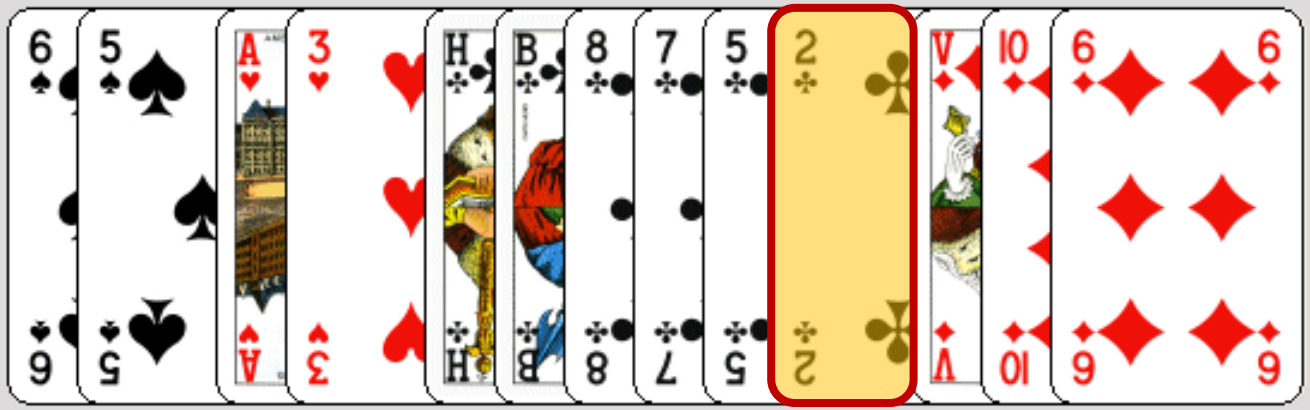

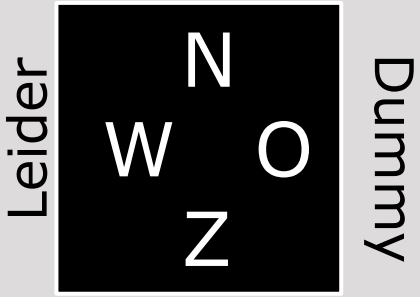


Langste kleur?

Kleintje belooft plaatje

# SA: welke uitkomst? (4)

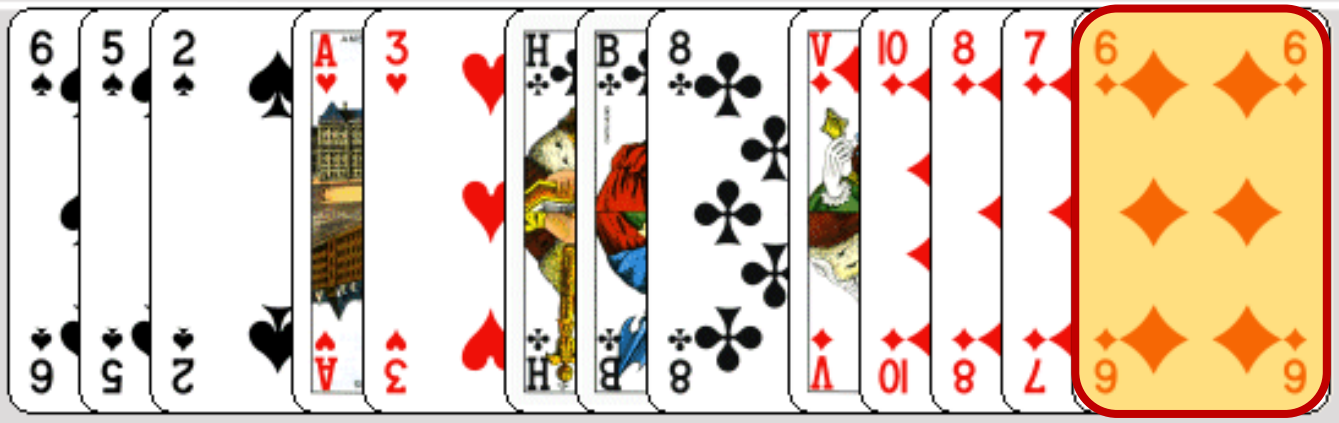

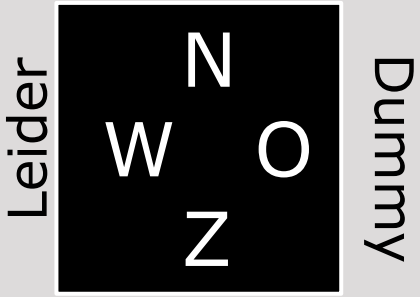


Langste kleur?

Kleintje belooft plaatje

# SA: welke uitkomst? (5)

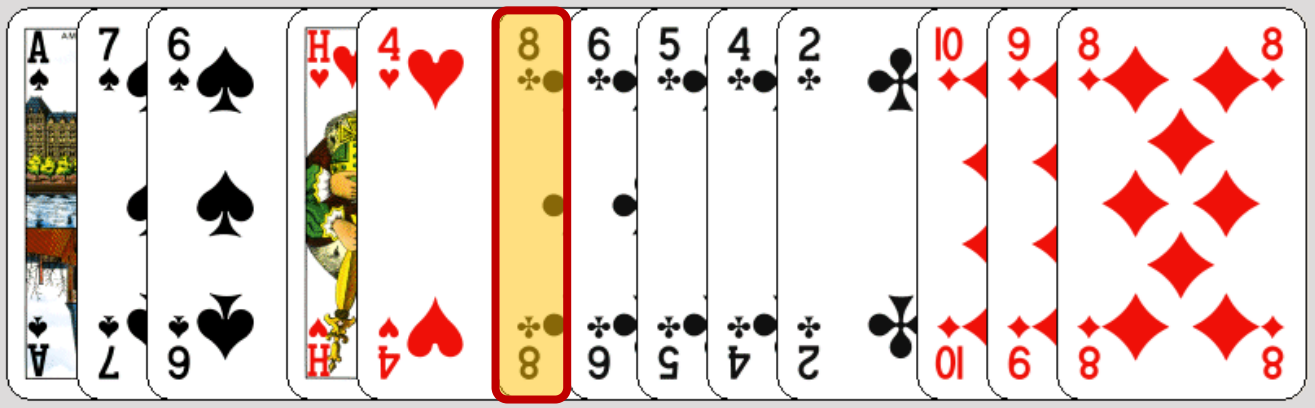

Leider

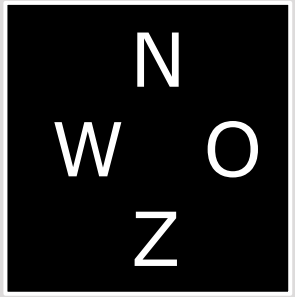


Dummy

Langste kleur?

Hoge middenkaart belooft niks

# SA: welke uitkomst? (6)

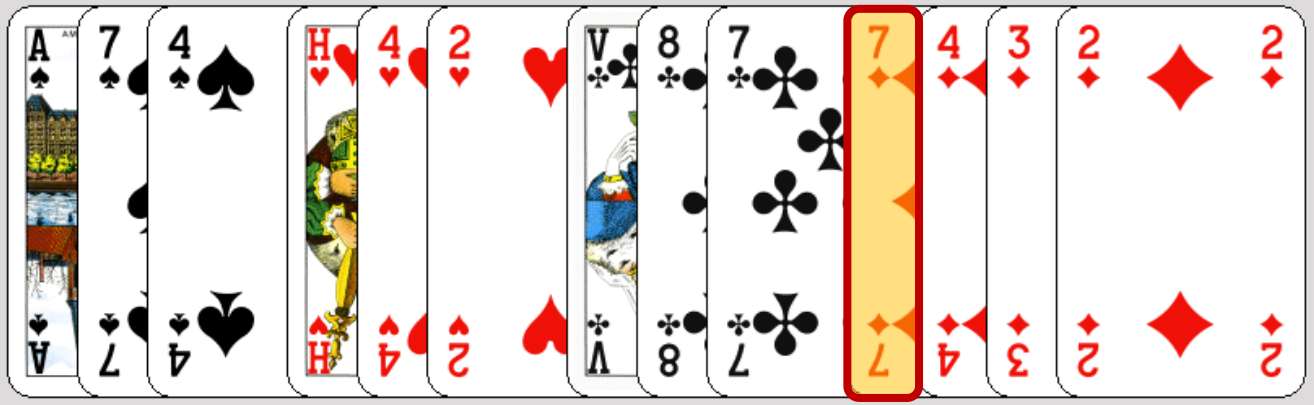

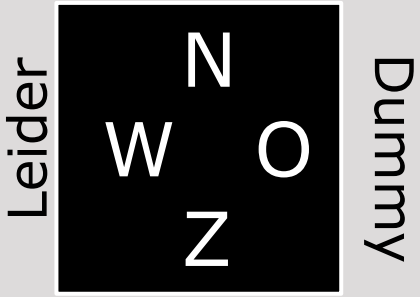


Langste kleur?

Hoge middenkaart belooft niks

# Uitkomst in een SA-contract

| | | |
|---|---|---|
| Honneur | (gebroken) Serie van 3 | Hoogste |
| Kleintje | Plaatje (1 of 2) | Laagste |
| Middenkaart | Geen plaatje | Hoogste |

# Tafelopdracht

Maak uit werkboek:

pag. 54:
opgave 1-6

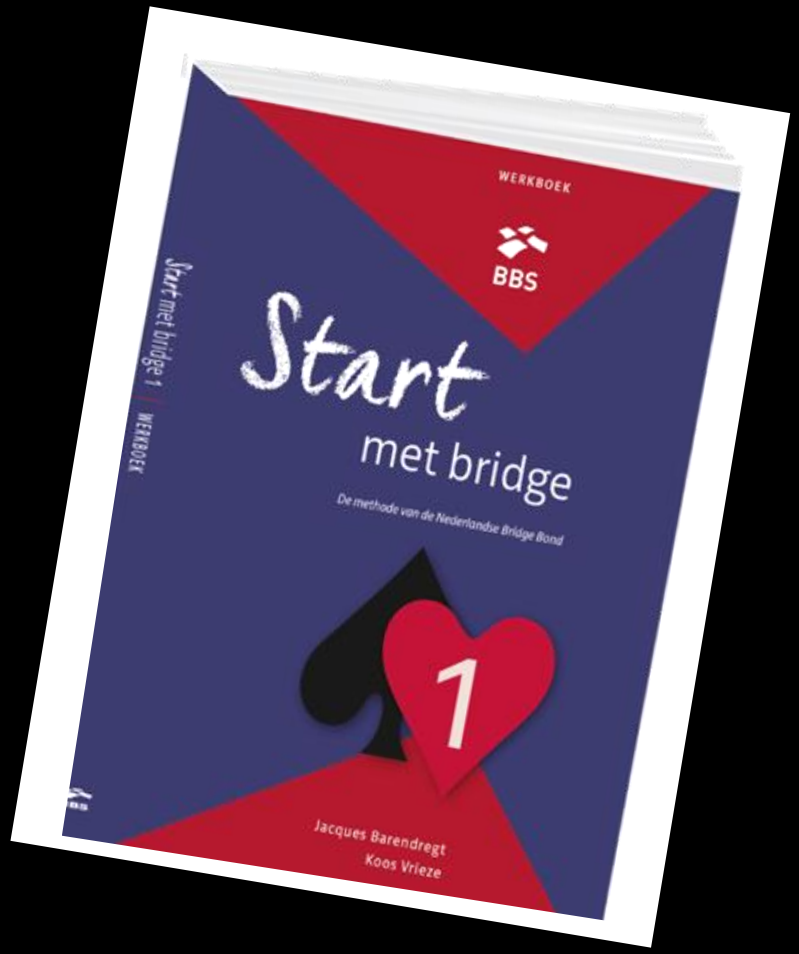

# Werkboek 5A-1

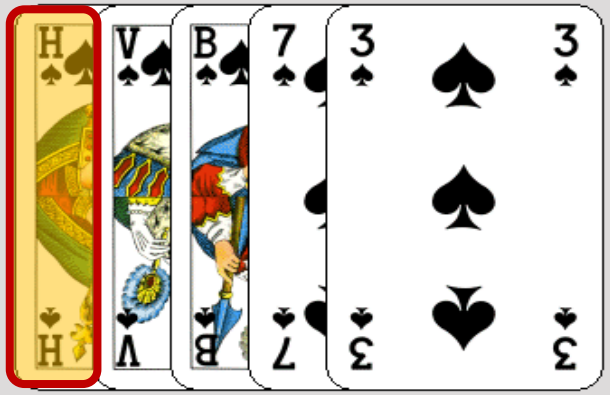

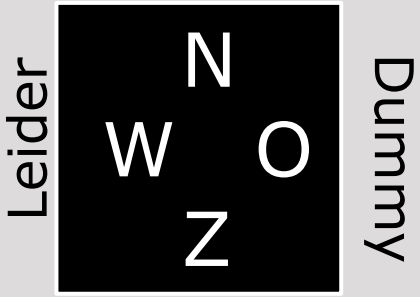


Waarmee uitkomen?

# Werkboek 5A-2

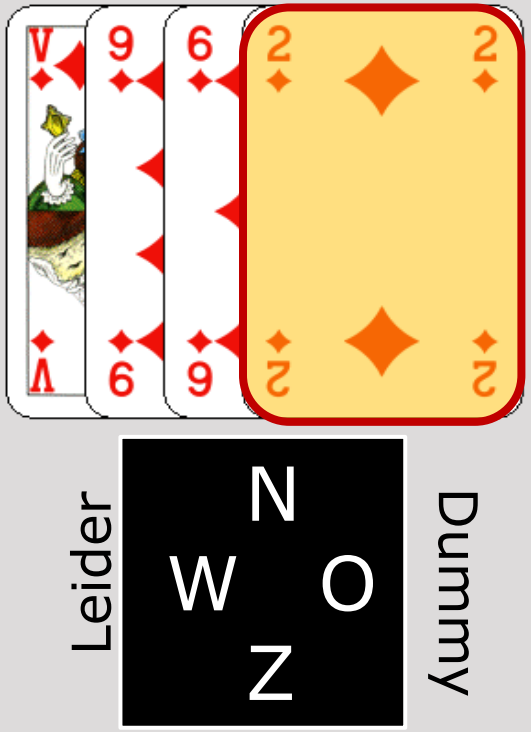


Waarmee uitkomen?

# Werkboek 5A-3

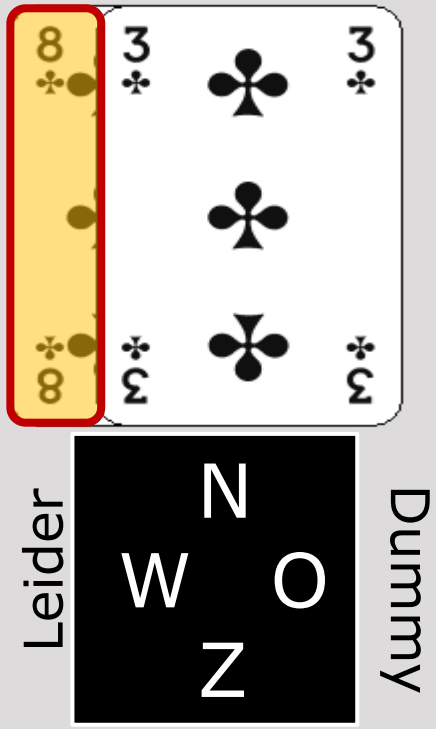


Waarmee uitkomen?

# Werkboek 5A-4

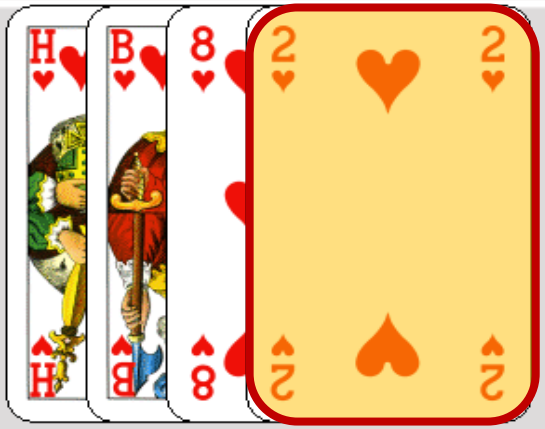

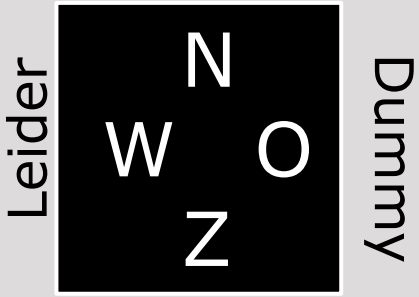


Waarmee uitkomen?

# Werkboek 5A-5

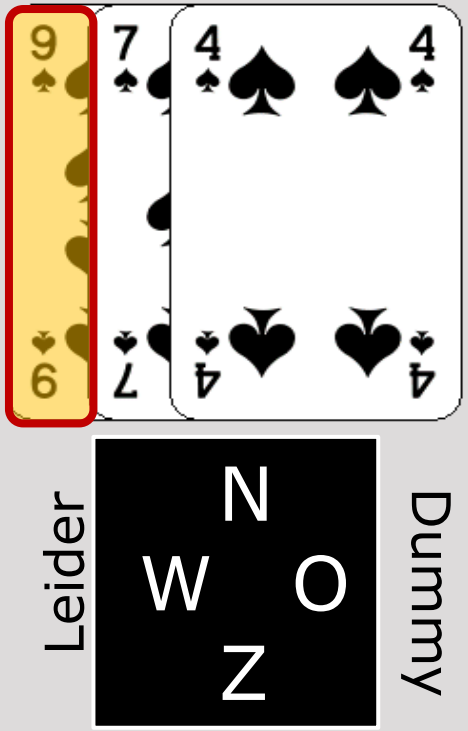


Waarmee uitkomen?

# Werkboek 5A-6

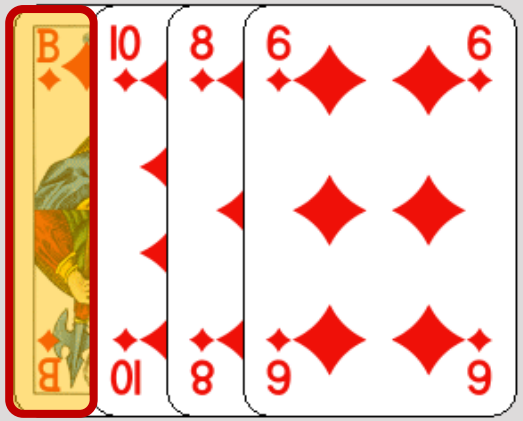


Leider

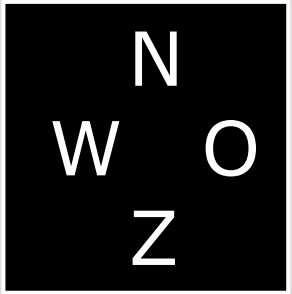


Dummy

Waarmee uitkomen?

# De derde man (1)

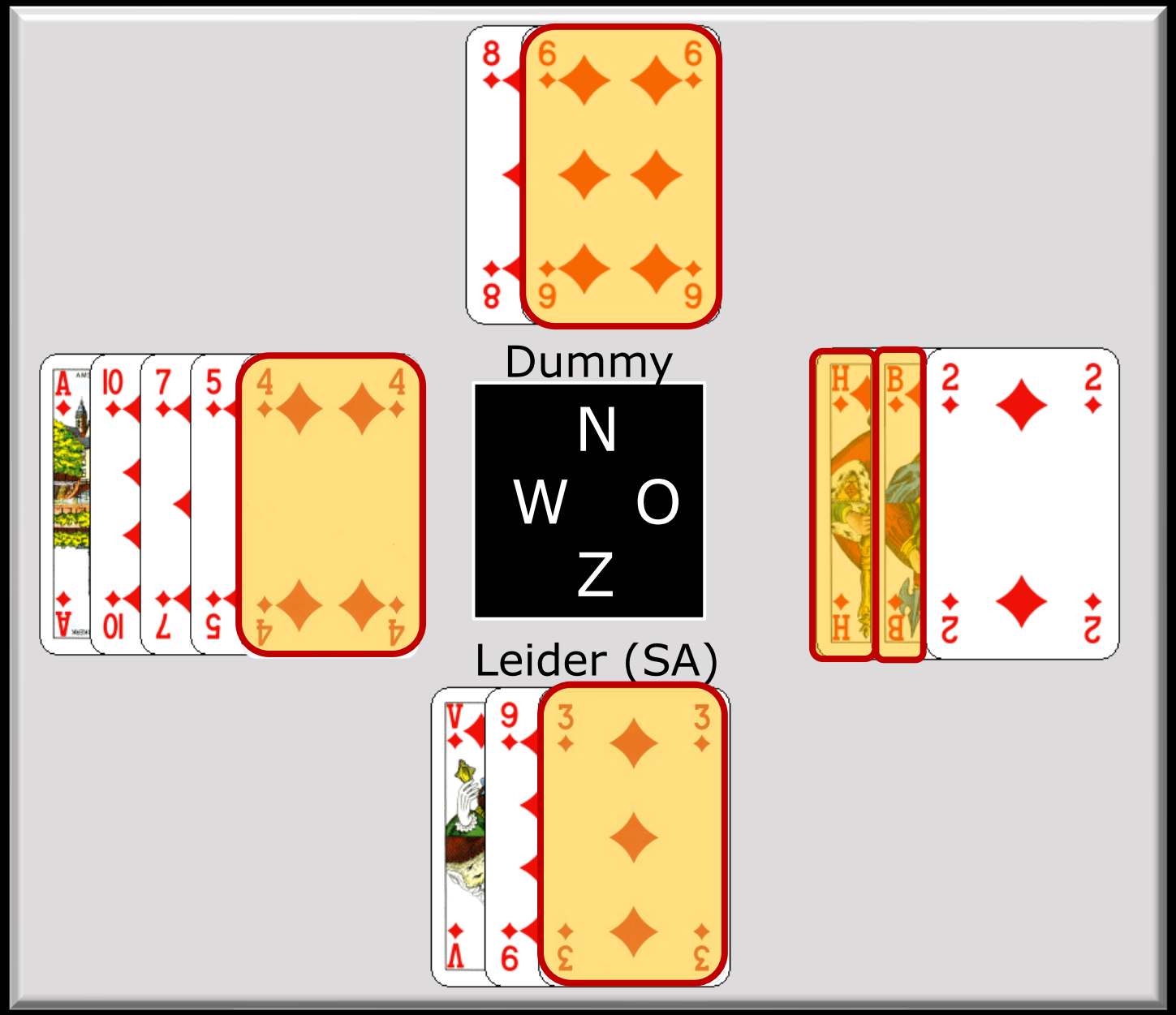


Wat belooft uitkomst?

Welke kaart oost?

# De derde man (2)

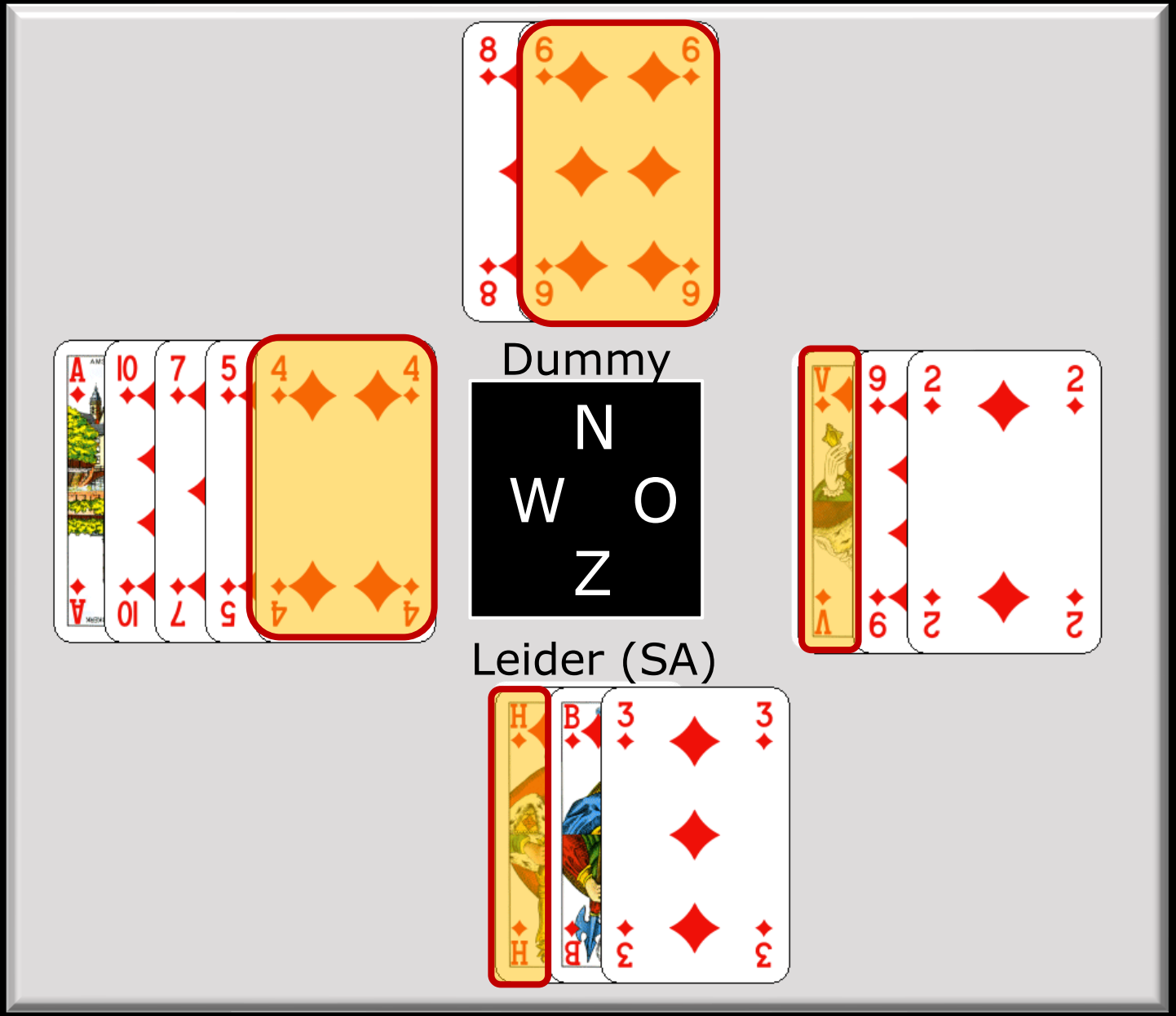


Wie heeft ♦B?

# De derde man (3)

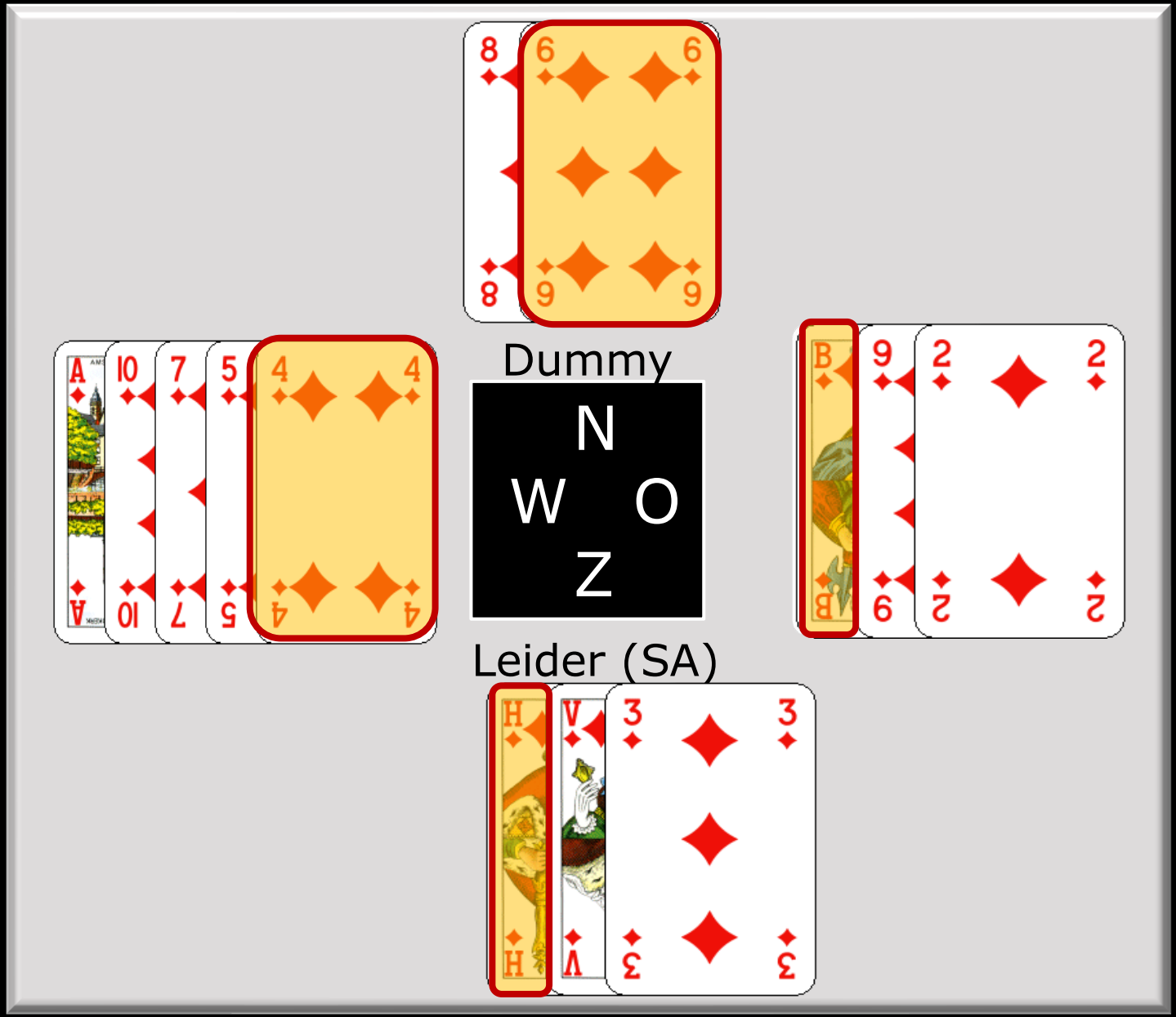


Wie heeft ♦V?

Oost of Zuid

# Tafelopdracht

Maak uit werkboek:

pag. 55:
opgave 10-11

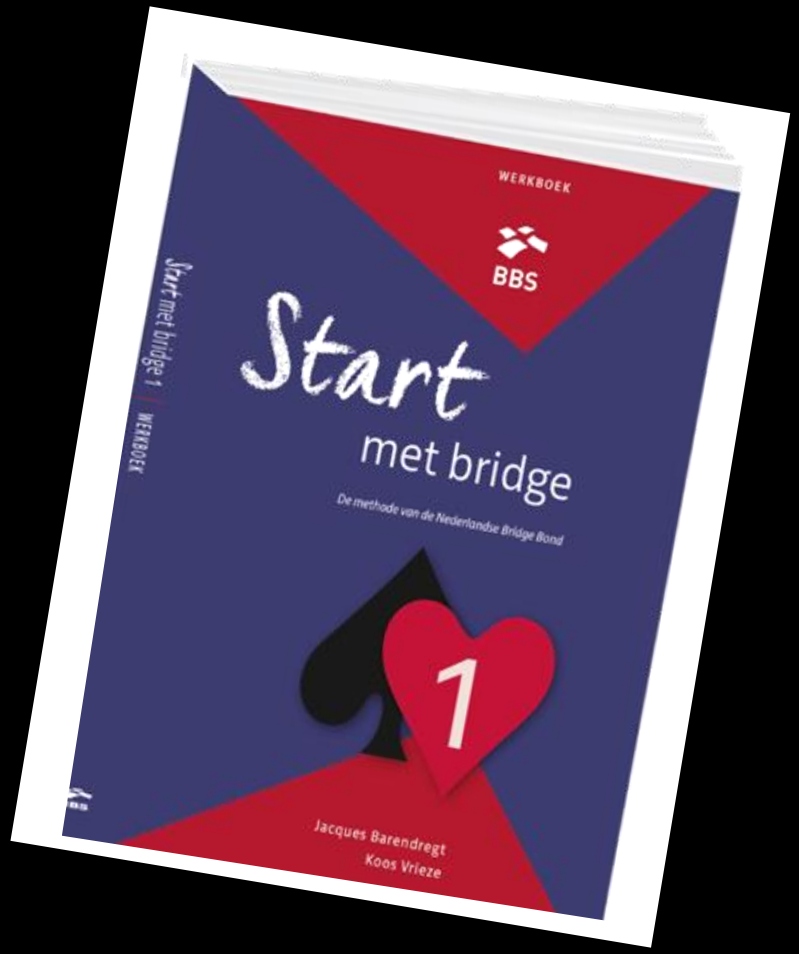

# Werkboek 5A-10

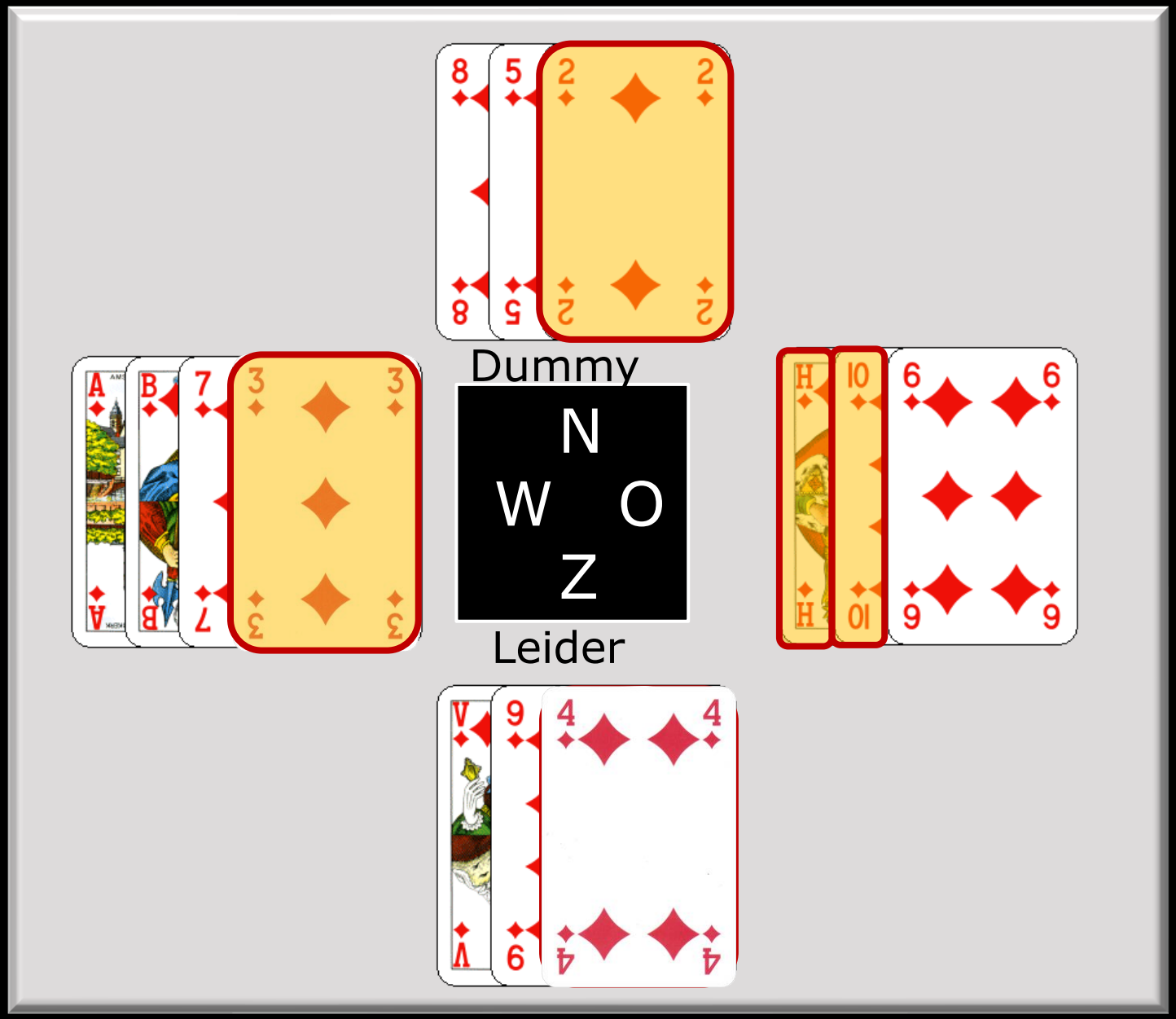


Wat speelt Oost?

Wat speelt Oost in 2e slag?

# Werkboek 5A-11

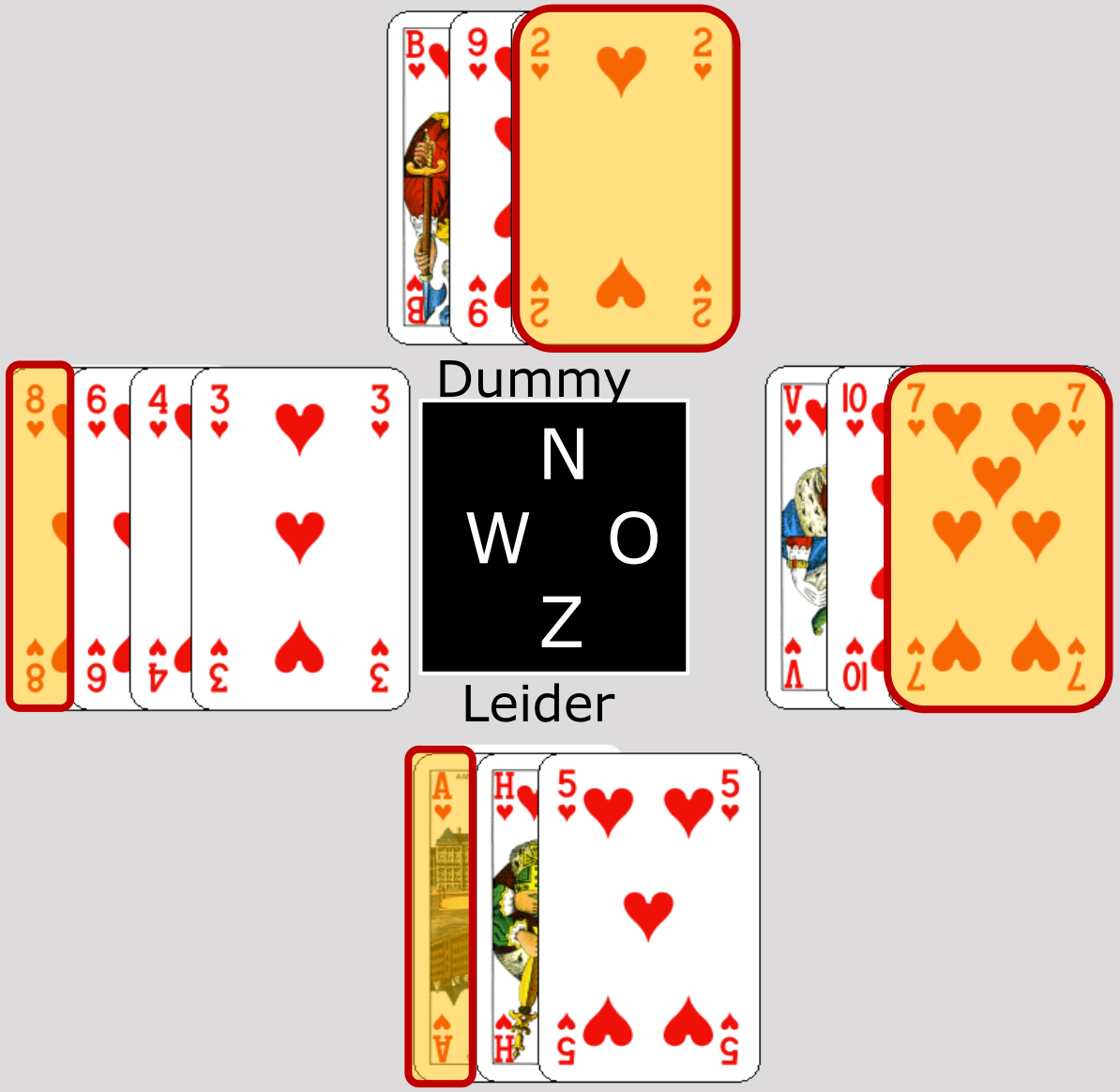


Wie heeft ♥A en ♥H?

Wat speelt Oost?

# Uitkomen in een troefcontract

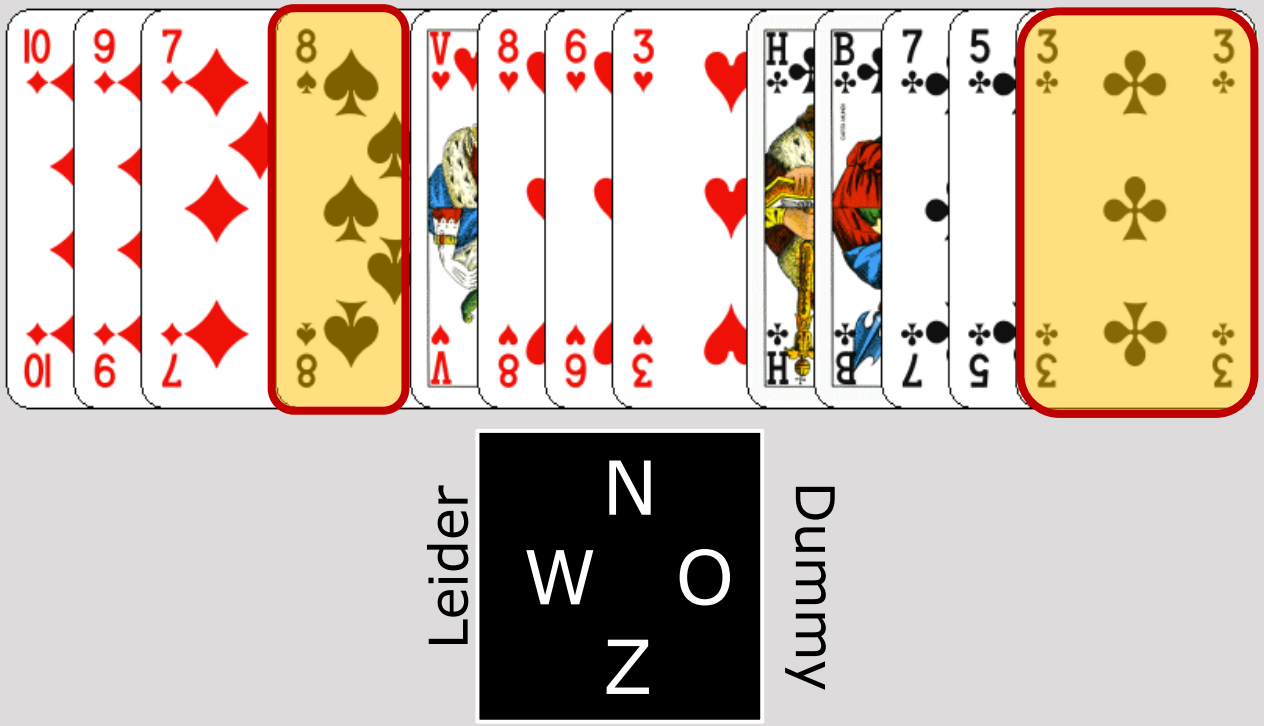


Beste uitkomst in SA?

Beste uitkomst in troefcontract?

# Het hele spel

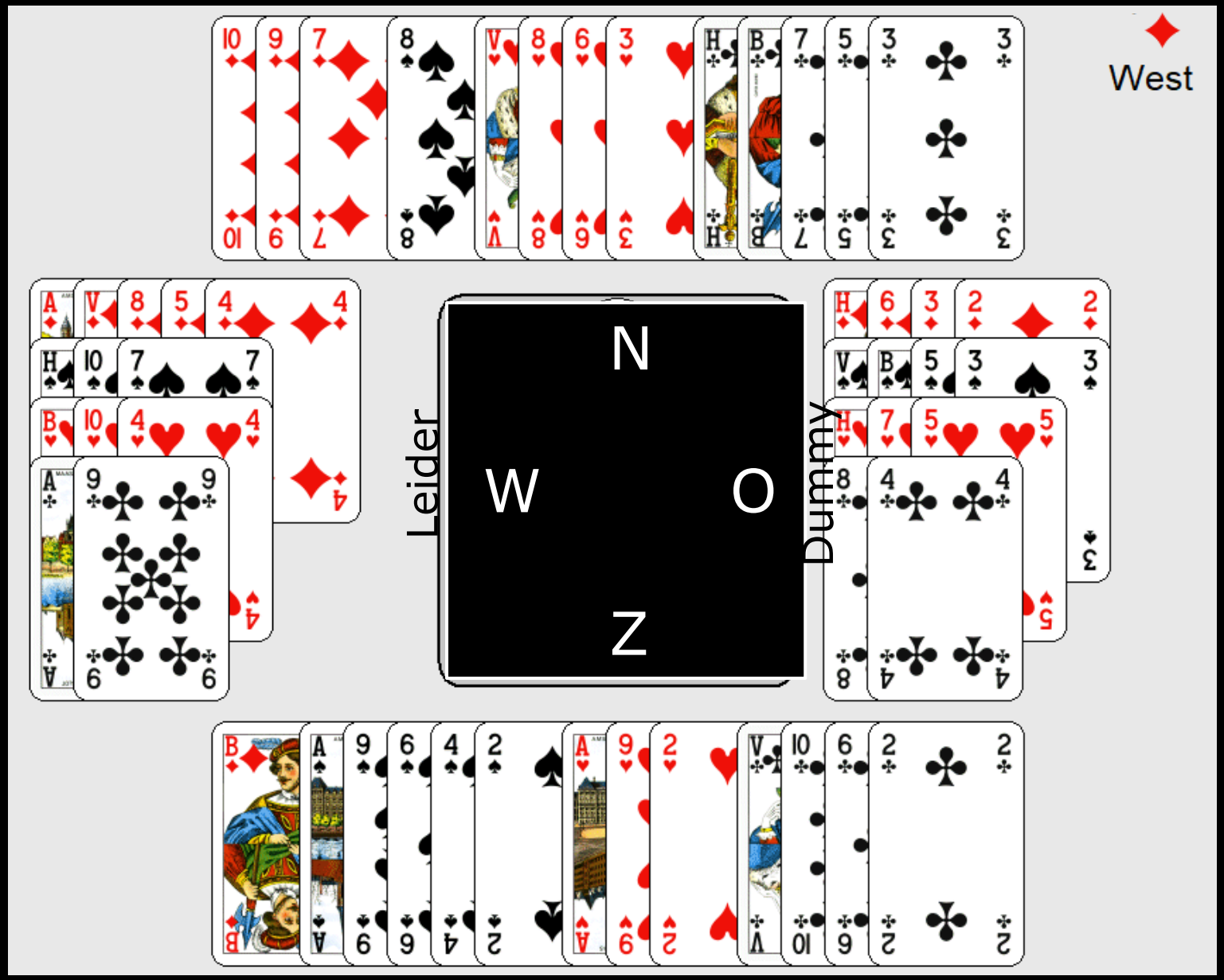


Zo maken NZ de eerste 4 slagen

| | W | N | O | Z |
|---|---|---|---|---|
| 1 | ♠7 | ♠8 | ♠3 | ♠A |
| 2 | ♠10 | ♦7 | ♠5 | ♠9 |
| 3 | ♥4 | ♥3 | ♥5 | ♥A |
| 4 | ♠H | ♦9 | ♠B | ♠2 |

# Ruiten troef: welke uitkomst? (1)

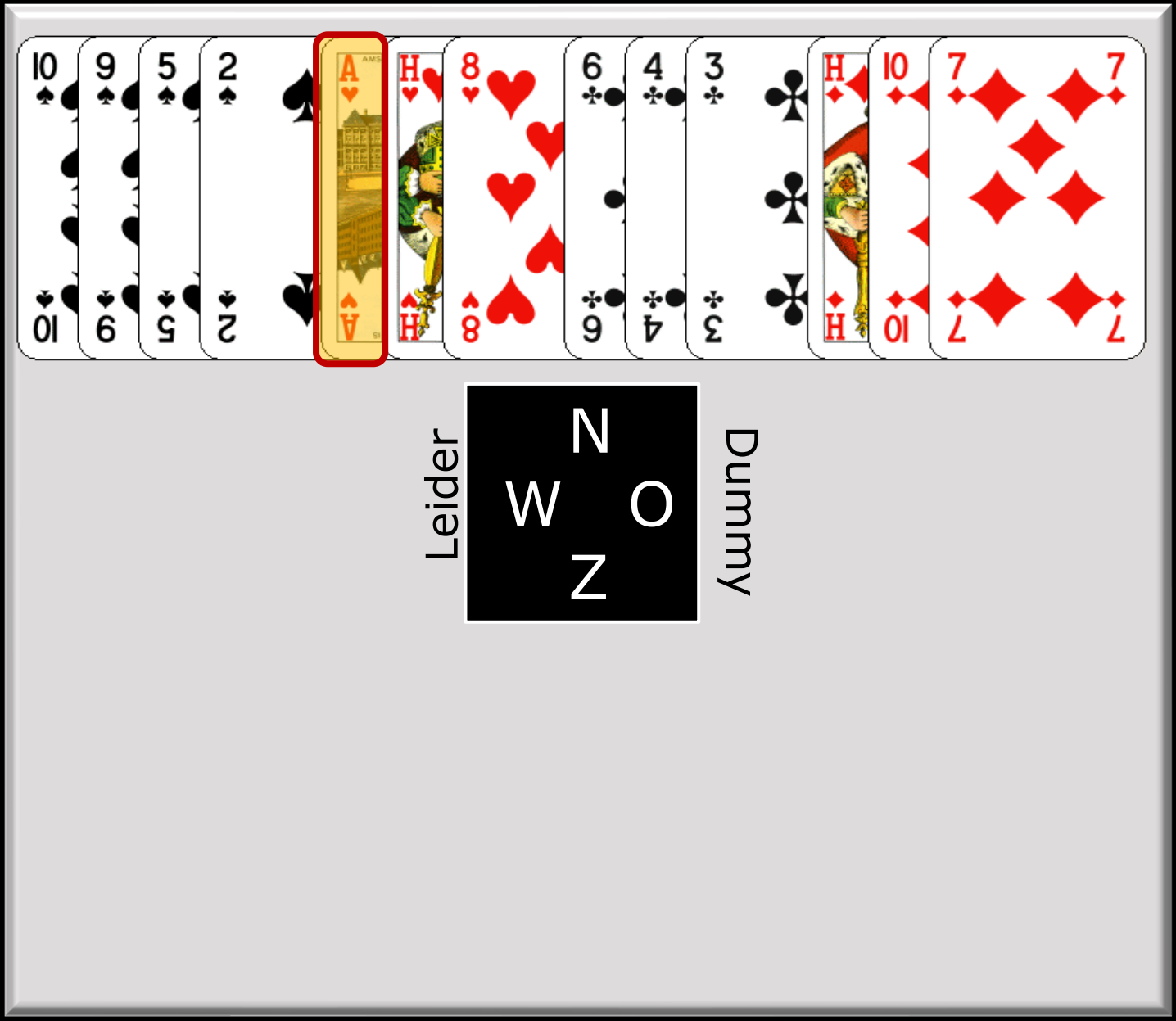


Beste uitkomst?

# Ruiten troef: welke uitkomst? (2)

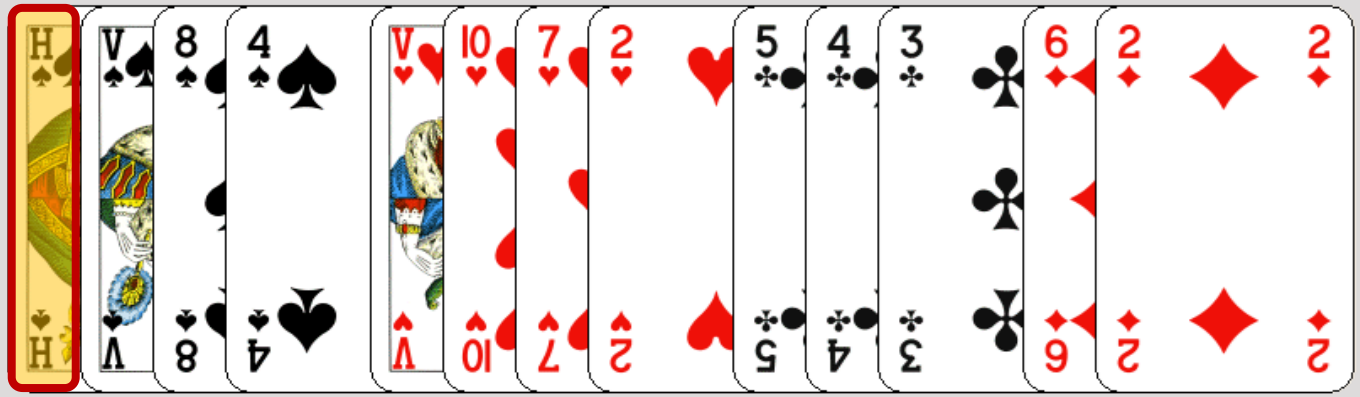

Leider

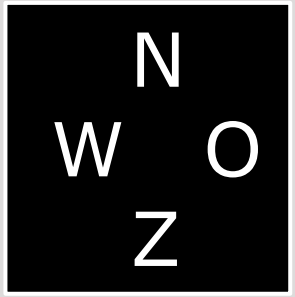


Dummy

Beste uitkomst?

# Ruiten troef: welke uitkomst? (3)

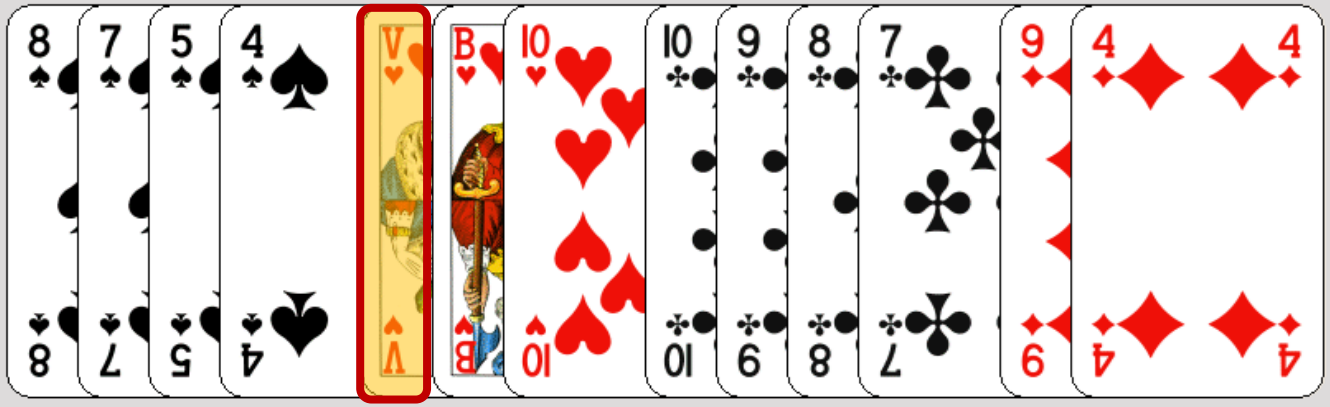

Leider

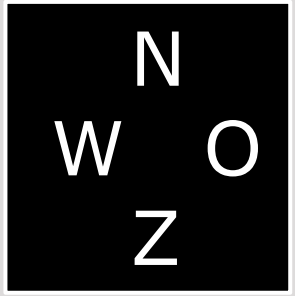


Dummy

Beste uitkomst?

# Ruiten troef: welke uitkomst? (4)

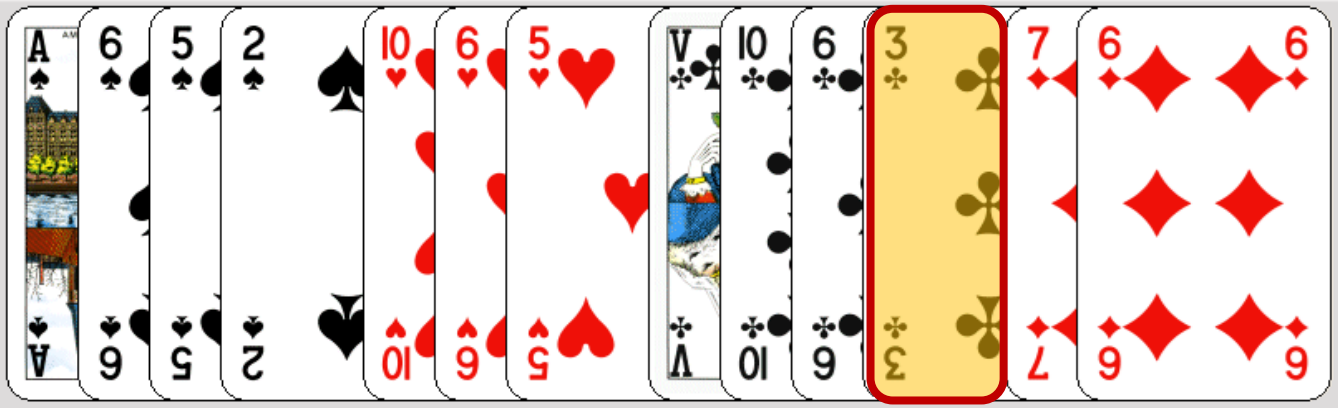

Leider

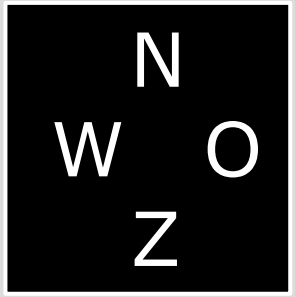


Dummy

Beste uitkomst?

# Ruiten troef: het hele spel (1)

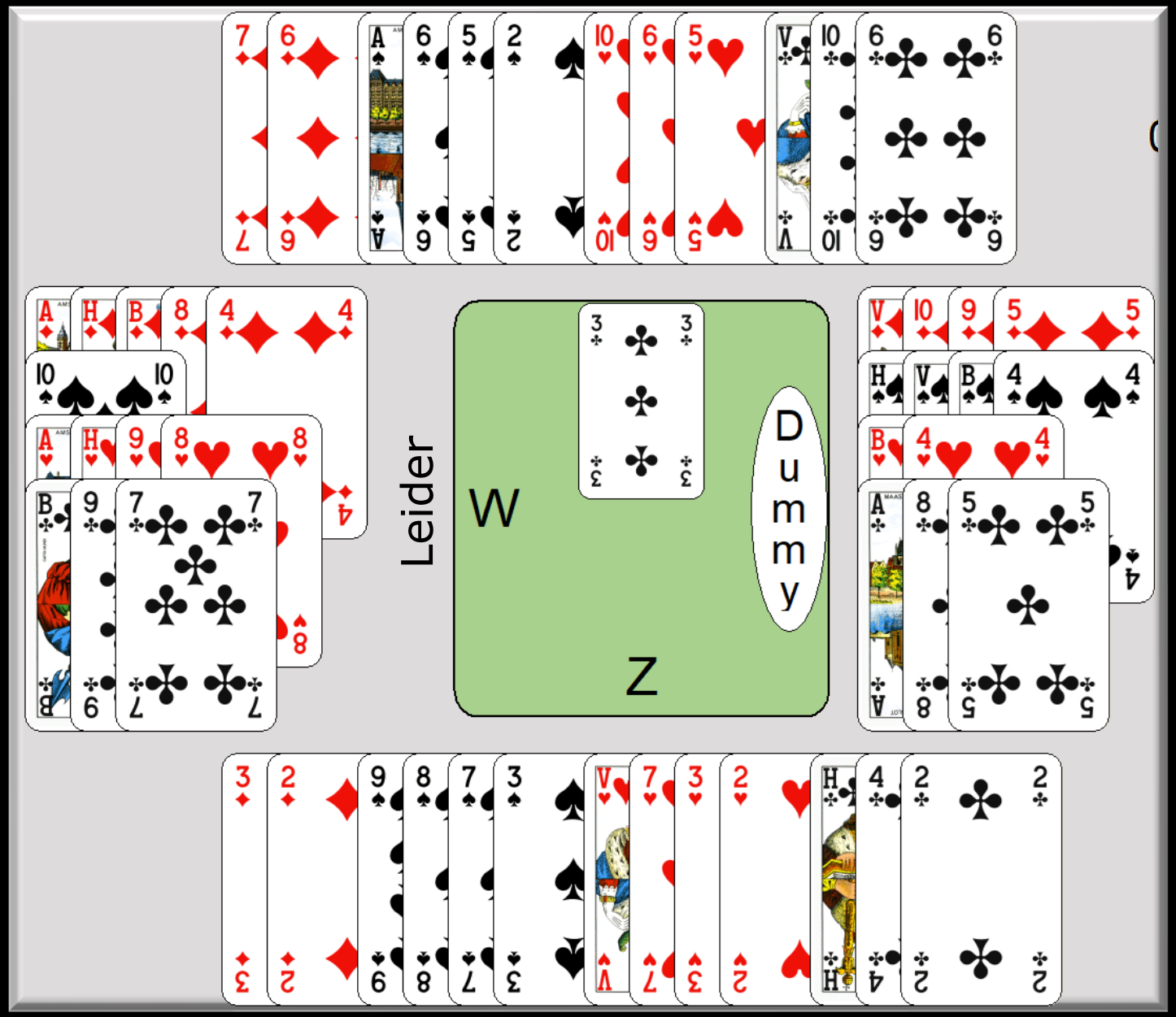


2 klaverslagen voor NZ

# Ruiten troef: het hele spel (2)

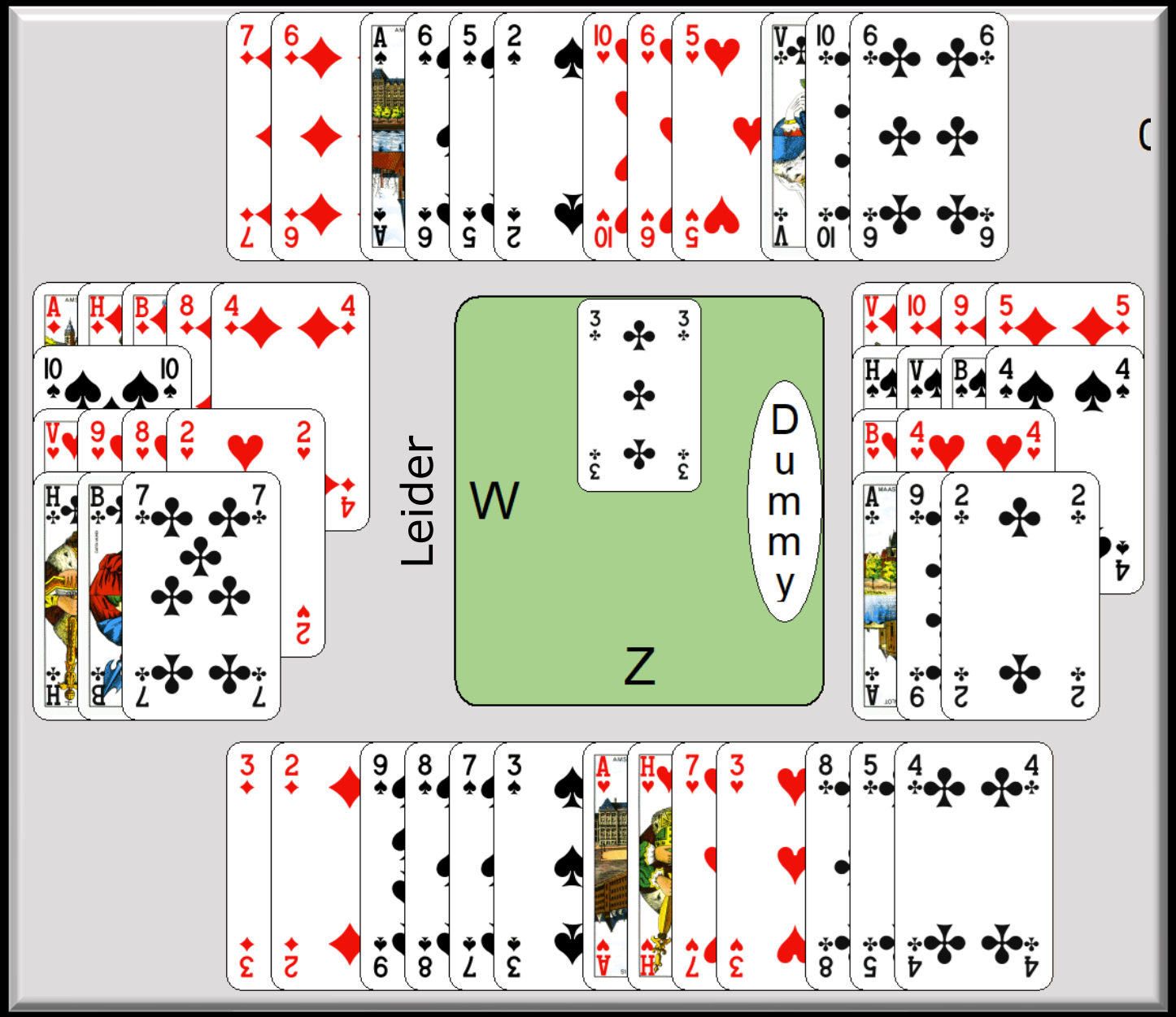


0 klaverslagen voor NZ

# Ruiten troef: welke uitkomst? (5)

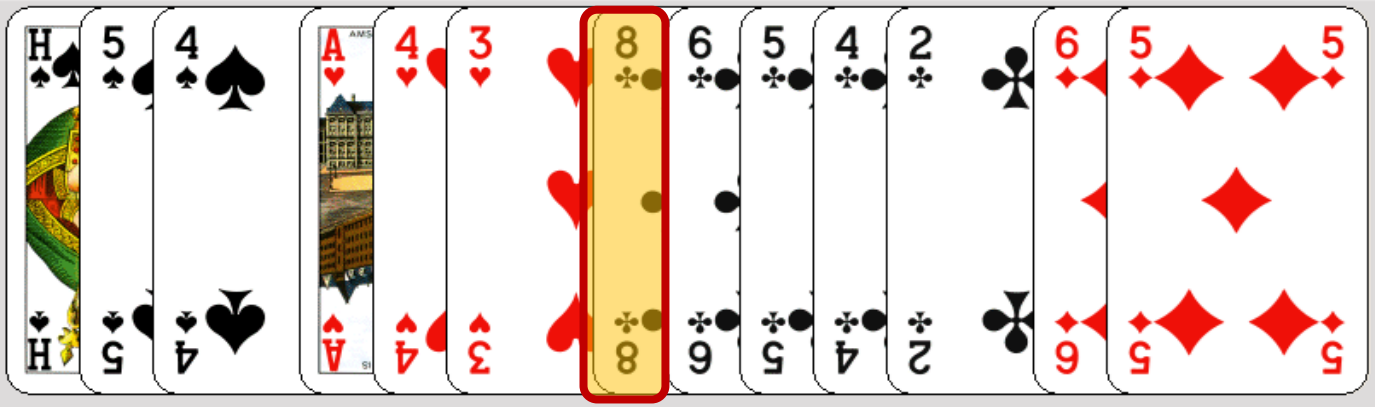

Leider N W O Z Dummy

Beste uitkomst?

# Ruiten troef: welke uitkomst? (6)

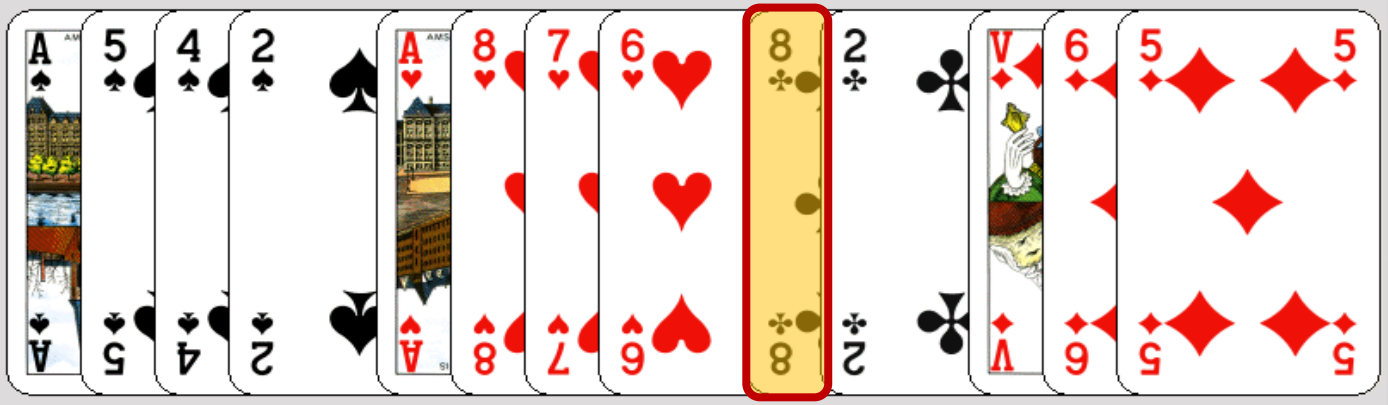

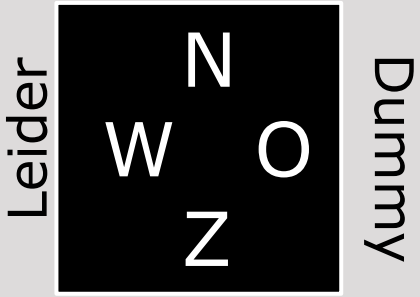


Beste uitkomst?

# Uitkomst in een troef-contract

| | | |
|---|---|---|
| Honneur | Setje van 2 | Hoogste |
| Kleintje | Plaatje ($3^{+}$krt met H, V of VB) | Laagste |
| Middenkaart | Geen plaatje (lange kleur, soms 2krt/1krt) | Hoogste |

# Tafelopdracht

Maak uit werkboek:

pag. 54:
opgave 16-18

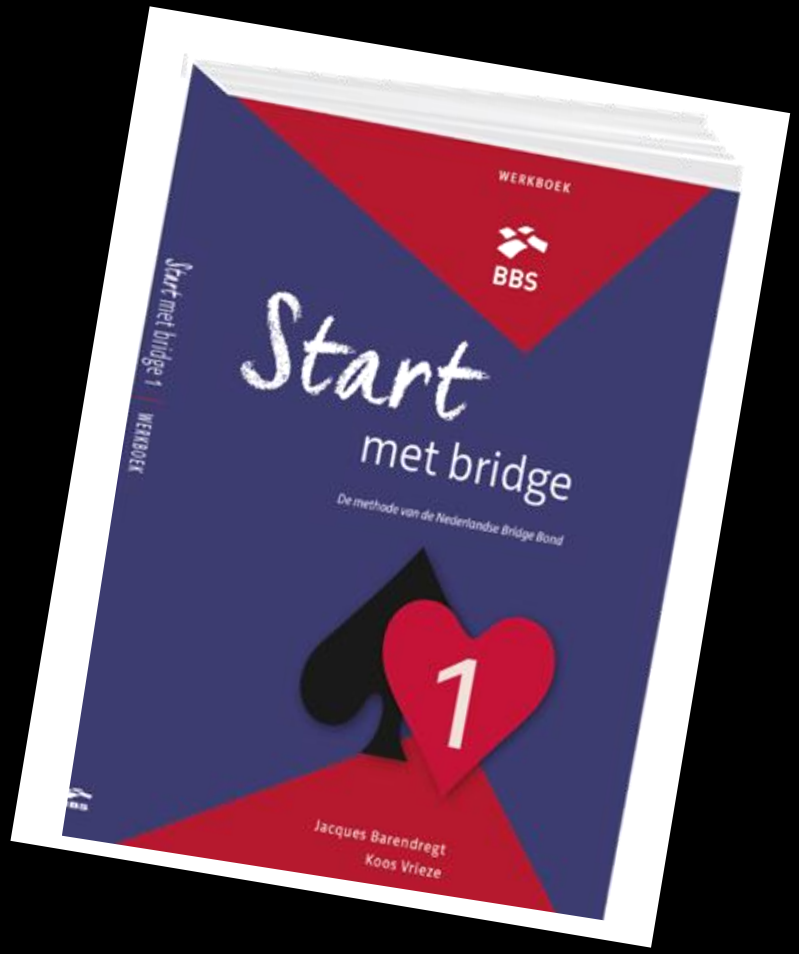

# Werkbook 5A-16: West leider in ruiten contract

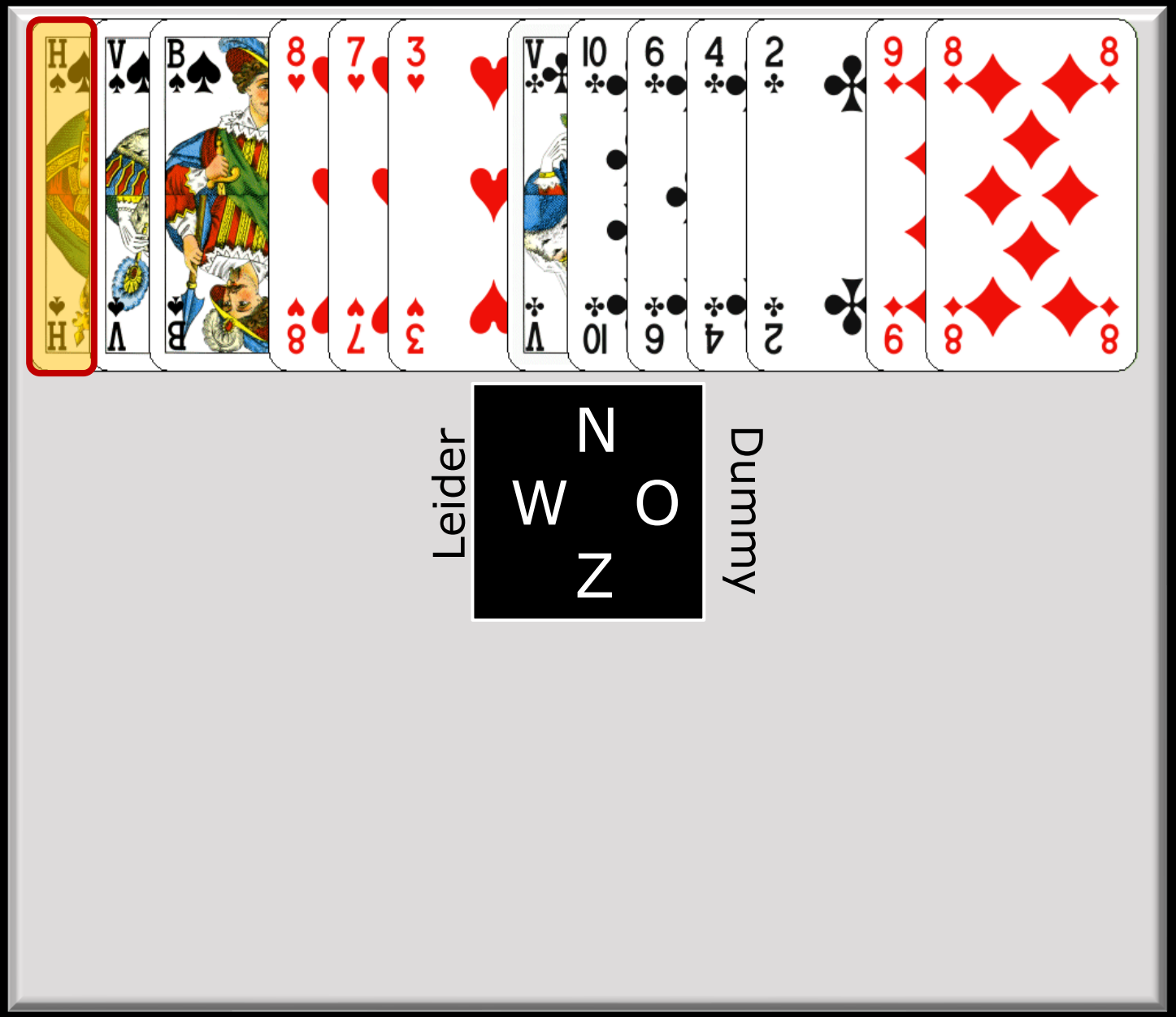


Waarmee uitkomen?

# Werkbook 5A-17: West leider in ruiten contract

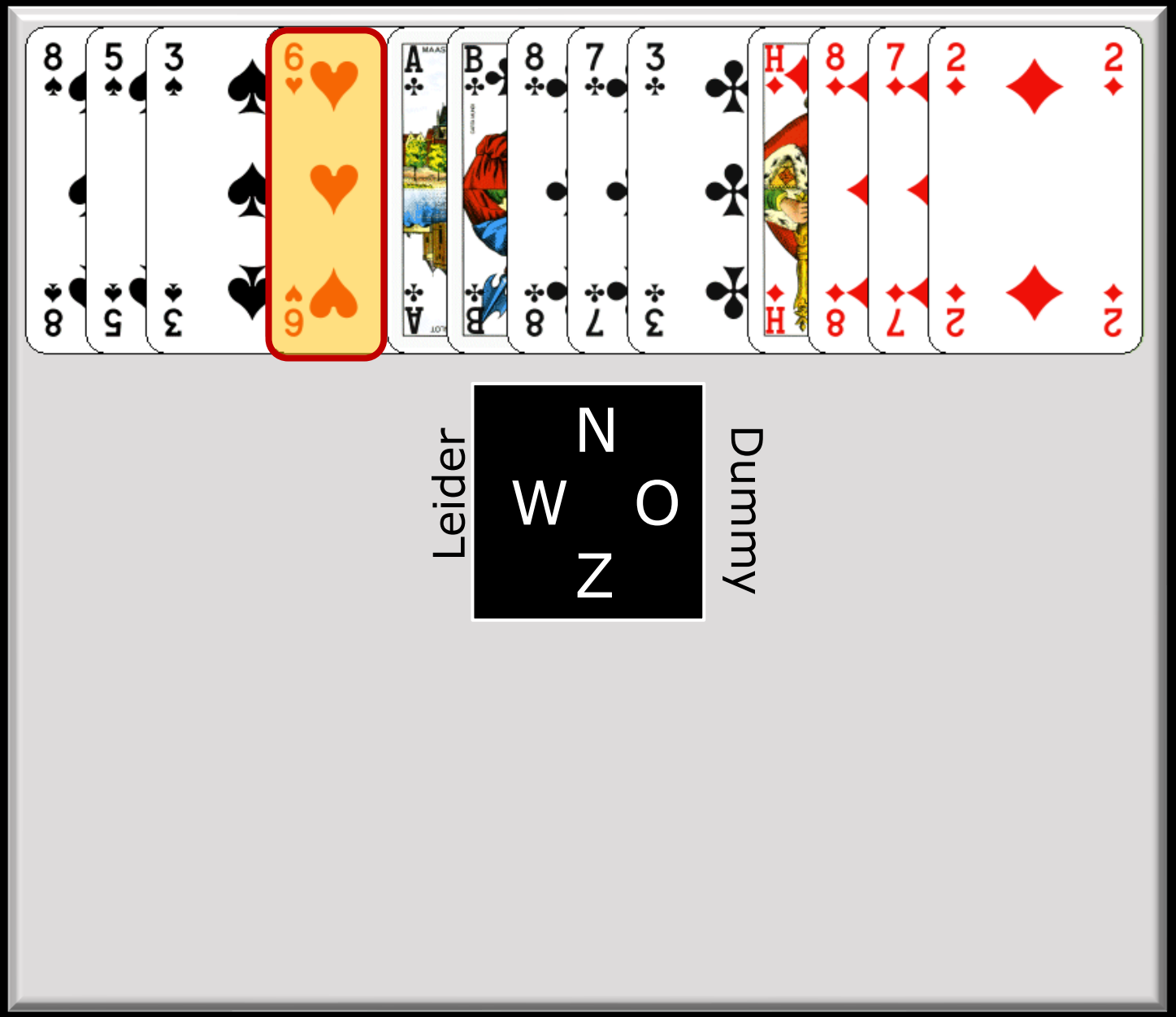


Waarmee uitkomen?

# Werkboek 5A-18: West leider in SA contract

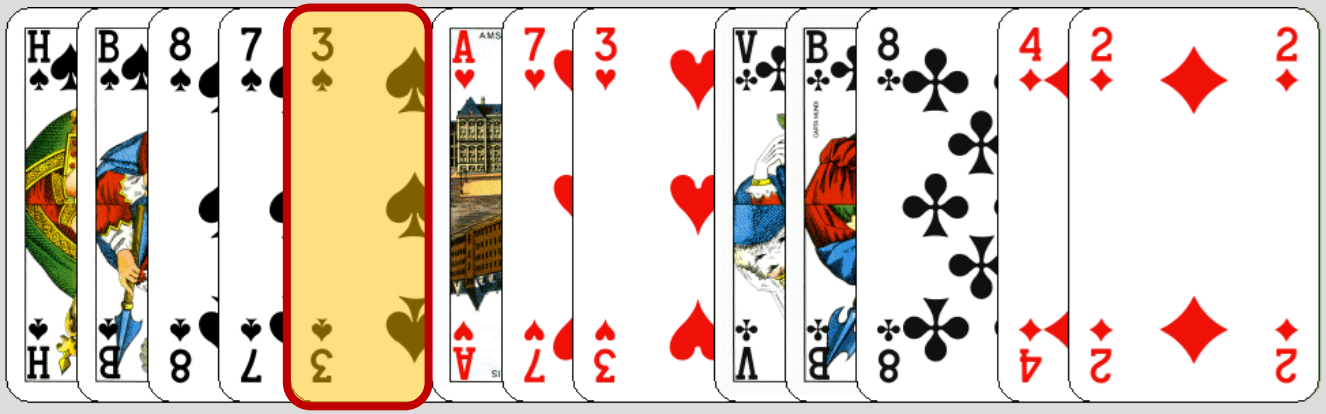

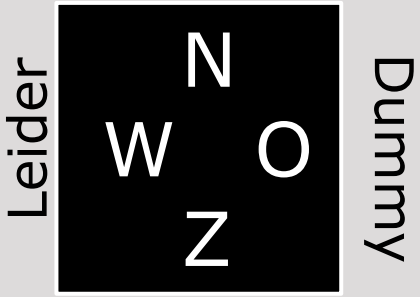


Waarmee uitkomen?

# Spel 1 - tegenspel

N Leider: SA manche
O start

Leider

N
W O
Z

Dummy

Doel N: 9 slagen

Doel O-W: 5 slagen

Werkkleur?:

snit op ♦H en ♣H

# Spel 2 - tegenspel

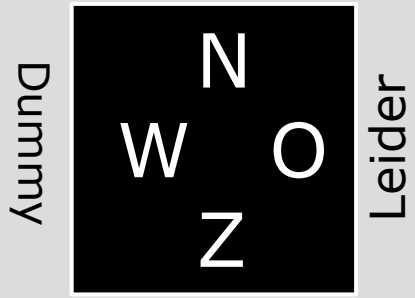

O Leider: SA manche
Z start

Doel oost: 9 slagen

Doel NZ: 5 slagen

Werkkleur?: ♥

# Spel 3 - tegenspel

Z Leider: ♥ manche
W start

Dummy

N
W O
Z

Leider

Doel Zuid:10 slagen

Doel OW: 4 slagen

Troeftrekken

# Spel 4 - tegenspel

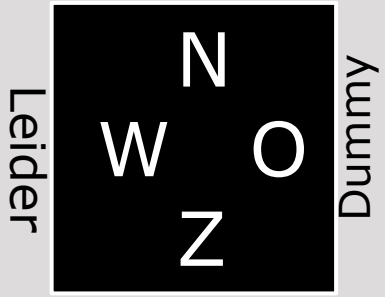

W Leider: ♠ troef
N start

Doel West: 10 slagen

Doel NZ: 4 slagen

troef trekken

naar de ♥V

# Spel 5 - tegenspel

N Leider: ♠ troef - manche
O start

Leider

N
W O
Z

Dummy

Doel N: 10 slagen

Doel OW: 4 slagen

Troef trekken

Snit op ♠H, ♦V en ♣HB

# Spel 6 - tegenspel

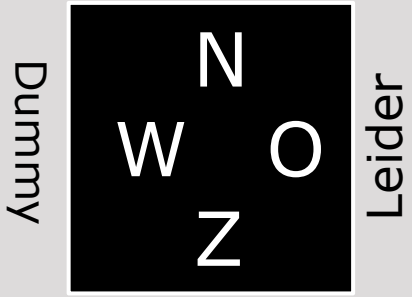

O Leider: ♠ troef - manche
Z start

Doel O: 10 slagen

Doel NZ: 4 slagen

Introever(s) Zuid

# Spel 7 - tegenspel

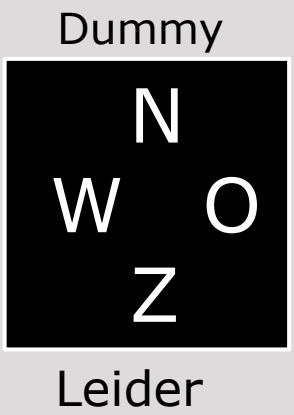

Z Leider: SA manche
W start

Doel Zuid: 9 slagen

Doel OW: 5 slagen

Snit op ♦H en ♥H

# Spel 8 - tegenspel

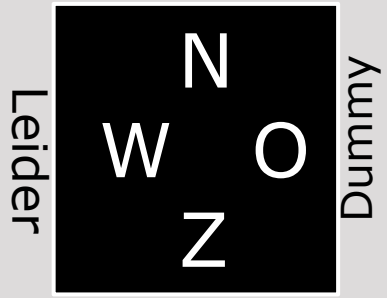

W Leider: SA manche
N start

Doel West: 9 slagen

Doel NZ: 5 slagen

snit op ♦H

# Huiswerk

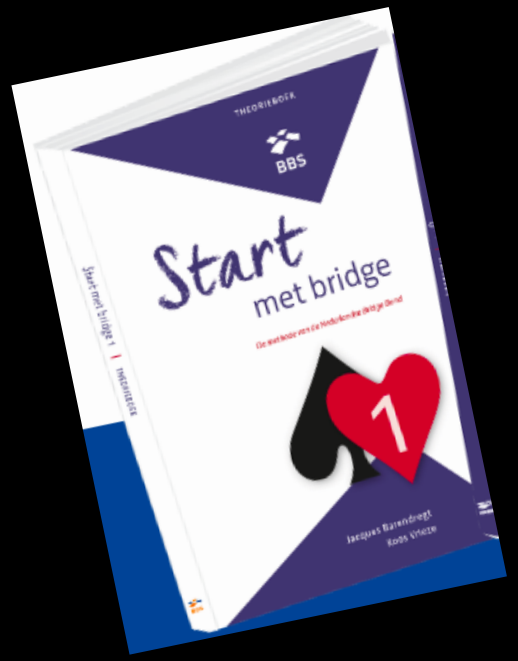


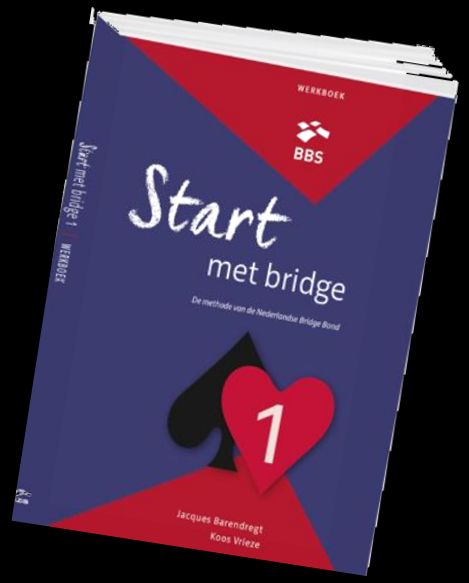


Theorieboek: hoofdstuk 5

Werkboek: hoofdstuk 5

Oefen Starters-bridge op BIC